Collaborate

Name _____

Work with a partner. Find each sum. Show your work using drawings.

1. $5 + 6 =$

Show your work.

2. $-3 + (-5) =$

3. $-5 + (-4) =$

4. $7 + 3 =$

5. $-6 + 5 =$

6. $-2 + 7 =$

7. $8 + (-3) =$

8. $3 + (-6) =$

Copyright © The McGraw-Hill Companies, Inc.

Show the addition problem on the number line.

$-5+8$

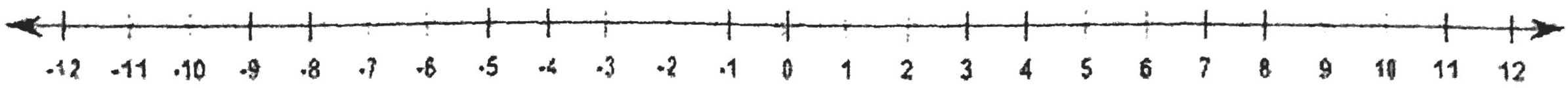

$-3+-7$

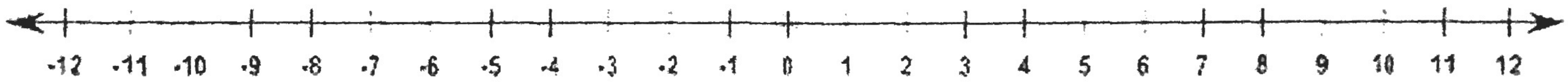

$9+(-6)$

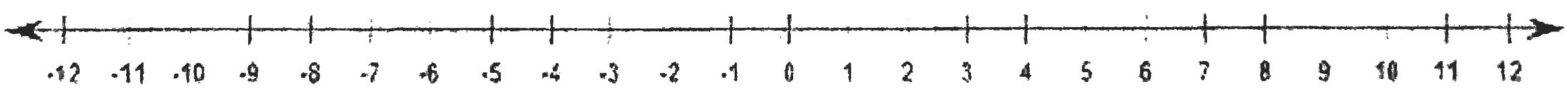

$3+9$

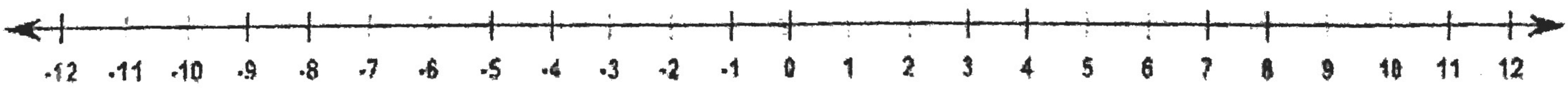

$-8+12$

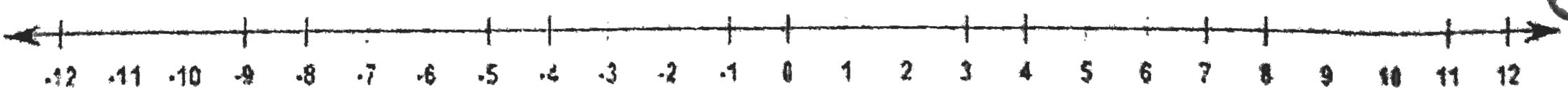